collegebatch.com

click to campus

IIHM eCHAT 2015 Question Paper PDF

International Institute of Hotel Management (IIHM) Common Hotel and Hospitality Admissions Test

Download more IIHM eCHAT Previous Year Question Papers: Click Here

eCHAT 2015 Sample Question Paper

General Awareness

1. Which country launched the first artificial satellite?

   a) USA

   b) Britain

   c) USSR

   d) France

   Ans (c)

2. Jaspal Rana is the name associated with which of the following games?

   a) Boxing

   b) Archery

   c) Shooting

   d) Weightlifting

   Ans (c)

3. The Union tourism ministry has launched an initiative on ‘safe and honourable tourism’ which would essentially promote the cause of protecting

   a) Women

   b) Children

   c) Women and children

   d) Seiner Citizen

   Ans (c)

4. The system of dual citizenship exists in

   a) India

eCHAT 2015 Sample Question Paper

b) France

c) United Kingdom

d) USA

Ans (d)

5. Which among the following substances can be used as a Food preservative?

a) Vinegar

b) Potassium permanganate

c) Sodium Benzoate

d) Sodium Hydroxide

Ans (c)

6. In which of the following states is located KG-D6 oil & gas field of Reliance Industries?

a) Gujarat

b) Maharashtra

c) Andhra Pradesh

d) Karnataka

Ans (c)

7. Clotting of the blood is related to which of the following Vitamins?

a) D

b) K

c) C

d) B

eCHAT 2015 Sample Question Paper

Ans (b)

8. Bagasse, a bye product of sugarcane is mostly used in manufacturing which of the following?

   a) Alcohol

   b) Paper

   c) Brushes

   d) Fertilizers

   Ans (b)

9. Which of the following is a part of Hospitality Industry?

   a) Hotel

   b) Cruise liners

   c) Airlines

   d) All of the Above

   Ans (d)

10. The following is a preparation of coffee

    a) Cappuccino

    b) Espresso

    c) Irish Coffee

    d) All of the Above

    Ans (d)

English

eCHAT 2015 Sample Question Paper

1. Use the right word In the right place. What·····—·_- has the new administration had on the Investors?

   a) effect

   b) affect

   c) iffect

   d) etoct

   Ans (a)

2. Use the right word in the right place. There is no sense ———— carrying on that way.

   a) if

   b) in

   c) of

   d) off

   Ans (b)

3. Find the meaning of the word: BUMBERSHOOT

   a) umbrella

   b) riffe

   c) spring season

   d) dart game

   Ans (a)

4. Find the meaning of the word: PECKISH

   a) loving

eCHAT 2015 Sample Question Paper

b) plump

c) hungry

d) fasting

Ans (c)

5. Find the closest meaning of this word: PROTUBERANT

a) pointing upwards

b) pointing downwards

c) pointing by side

d) bulging outwards

Ans (d)

6. The letter L has disappeared from the words given here By restoring Ihe number of L's in The parenthesis, can you identify the original word? AISE

a) laise

b) allse

c) aisle

d) alaise

Ans (c)

7. The letter L has disappeared from the words given here By restoring the number of L's in the parenthesis, can you identify the original word? AMA

a) lama

b) llama

c) amal

eCHAT 2015 Sample Question Paper

d) mamla

Ans (b)

8. Find out the word from the following that is misspell.

a) ALRIGHT

b) COOLLY

c) SUPERSEDE

d) DISAPPEAR

Ans (a)

9. Find out the word from Ihe following thai is misspelled.

a) INOCULATE

b) DEFINITELY

c) RECOMMEND

d) RESISTANT

Ans (d)

10. Choose the correct alternative to fill in the blank. There will be a rush for seats when Ihe train ———

a) will arrive

b) arrived

c) is arriving

d) arrives.

Ans (d)

Aptitude

eCHAT 2015 Sample Question Paper

1. The area from an arc to the centre of circle is 12.4 sq.cm, If this arc subtends an angle of at the centre, what will be the area of the remaining part of the circle?

   a) 70 sq cm

   b) 80 sq cm

   c) 62 sq cm

   d) 85 sq cm

   Ans (c)

2. A student walks from his house at a speed of 4 km/hr and reaches his school 5 minutes late. If his speed had been 5 km/hr, he would have reached 10 minutes

   a) 4 km

   b) 4.5 km

   c) 5 km

   d) 5.5 km

   Ans (c)

3. The difference between the square of two nos is 256000 and the sum of the number is 1000. The nos are:

   a) 628, 372

   b) 600, 400

   c) 640, 630

   d) None

   Ans (a)

4. The radius of a circle is increased so that its circumference Is increased by 5%, area of the circle will increase by

eCHAT 2015 Sample Question Paper

a) 0.1

b) 0.1025

c) 0.0875

d) 0.105

Ans (b)

5. The speed of a boat downstream is 15 kmihr and the speed of the stream is 1.5 km/hr. the speed of upstream is

a) 13.5 km/hr

b) 16.5 km/hr

c) 12 km/hr

d) 8.25 km/hr

Ans (c)

6. A school has 20 teachers. One of them retires at the age of 60 years and a new teacher replaces him. This change reduces the average age of the staff by 2 years.

a) 28 years

b) 25 years

c) 20 years

d) 18 years

Ans (c)

7. If the price of sugar increased by 25%, by what percentage should a housewife decrease her consumption so that her expenditure on sugar remains the same?

a) 0.2

eCHAT 2015 Sample Question Paper

b) 0.25

c) 0.1

d) 0.3

Ans (a)

8. Two cyclist A and B start from the same place at the same time, one going towards north at 18 km/hr and other going towards south at 20 km/hr. What time will

a) 4 hrs 30 min

b) 4 hrs 45 min

c) 5 nrs 16 min

d) 2 hrs 30 min

Ans (d)

9. The length of the train that takes 8 seconds to pass a pole when it runs at a speed of 36 km/hr, is :

a) 288 metres

b) 45 metres

c) 48 metres

d) 80 metres

Ans (d)

10. If a man's rate with the current is12 kmlhr & the rate of the current is1.5 kmthr then man's rate against Current is

a) 9 km/hr

b) 6.75 km/hr

eCHAT 2015 Sample Question Paper

c) 5.25 km/hr

d) 7.5 km/hr

Ans (a)

Analytical Reasoning

1. Select the one which is different from the other three responses. Lion, Goat, Tortoise, Deer

   a) Lion

   b) Goat

   c) Tortoise

   d) Deer

   Ans (c)

2. Select the one which is different from the other three responses. Paper, Pencil, Crayon, Pen

   a) Paper

   b) Pencil

   c) Crayon

   d) Pen

   Ans (a)

3. A is The sister of B, B is The brother of C, C is Ihe son of D. How is D related to A? https://www.freshersnow.com/previous-year-question-papers/

   a) Mother

   b) Daughter

eCHAT 2015 Sample Question Paper

c) Son

d) Uncle

Ans (a)

4. Find a positive number which when increased by 17 is equal to 60 times the reciprocal of the number

a)3

b) 10

c) 17

d) 20

Ans (a)

5. Find the relation from the series. Bee is to Honey as Cow is to

a) Animal

b) Grass

c) Milk

d) Water

Ans (c)

6. Find the value from the series Rajan buys a clock for Rs. 120 and sold for Rs.l0S. The loss percent is

a)12.5%

b) 25%

c) 15%

d) 30%

eCHAT 2015 Sample Question Paper

Ans (a)

7. Find the logical reasoning from the series Statements: All wives are women She is a woman

   a) She is a wife

   b) She is a woman

   c) N/A

   d) N/A

   Ans (b)

8. Straighten the jumbled words and find out The odd man out:

   a) GEREN

   b) HTIEW

   c) UELB

   d) TERAW

   Ans (d)

9. Among five friends Dipti is in the middle by age. kamal is youngest. Ulka is older than Nayan but is younger than Alka and Dipti.Who is oldest among them?

   a) Atka

   b) Kamal

   c) Nayan

   d) Ulka

   Ans (a)

10. Ahmed is taller than Salim. Salim is not as tall as Ahmed but taller than Akbar. Soham too is not as tall as Salim but taller than Akbar. Who is the tallest

eCHAT 2015 Sample Question Paper

a) Salim

b) Akbar

c) Soham

d)Ahmed

Ans (d)